Reading from a stopwatch

Name:	Class:	Date:

Mark	/ 6	%

1)

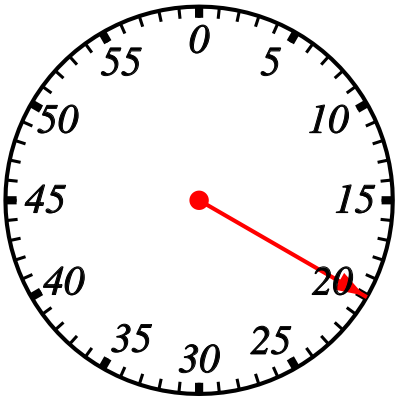

How many seconds have passed on the stopwatch? [1]

seconds

2)

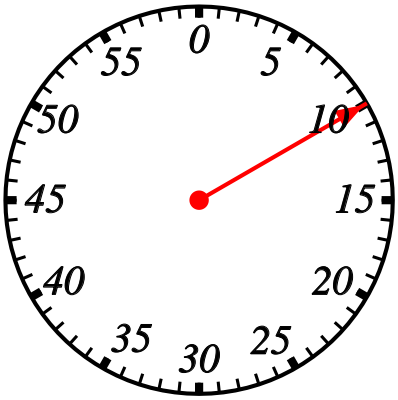

How many seconds have passed on the stopwatch? [1]

seconds

Copyright Mathster.com 2014. Licensed by Your School with permission to redistribute

3)

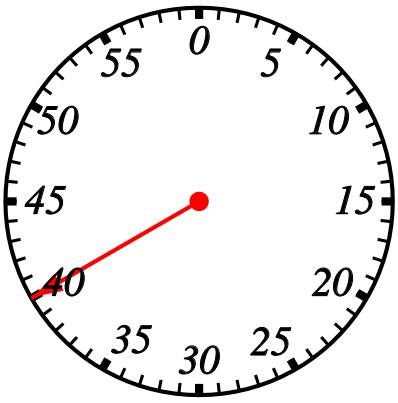

How many seconds have passed on the stopwatch? [1]

seconds

4)

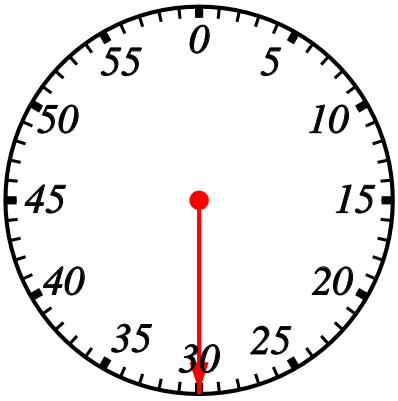

How many seconds have passed on the stopwatch? [1]

seconds

5)

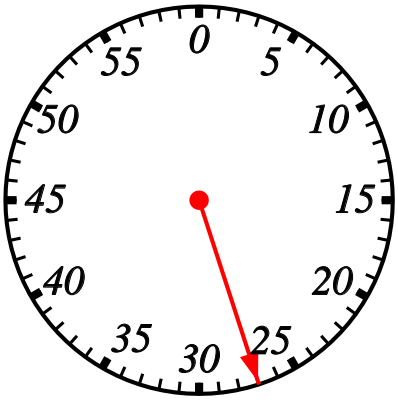

How many seconds have passed on the stopwatch? [1]

seconds

Copyright Mathster.com 2014. Licensed by Your School with permission to redistribute

6)

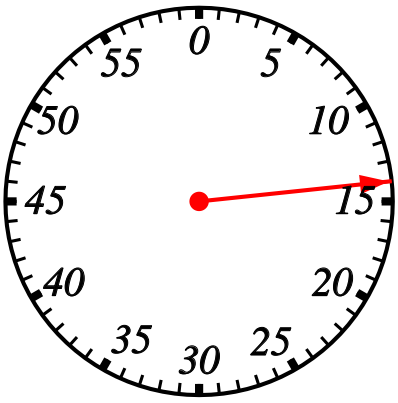

How many seconds have passed on the stopwatch? [1]

seconds

Copyright Mathster.com 2014. Licensed by Your School with permission to redistribute

Solutions for the assessment Reading from a stopwatch

1) 20 seconds

2) 10 seconds

3) 40 seconds

4) 30 seconds

5) 27 seconds

6) 14 seconds

Copyright Mathster.com 2014. Licensed by Your School with permission to redistribute